Auf 100 ergänzen am Zahlenstrich

Zeichne die Schritte ein.

63 + __37__ = 100

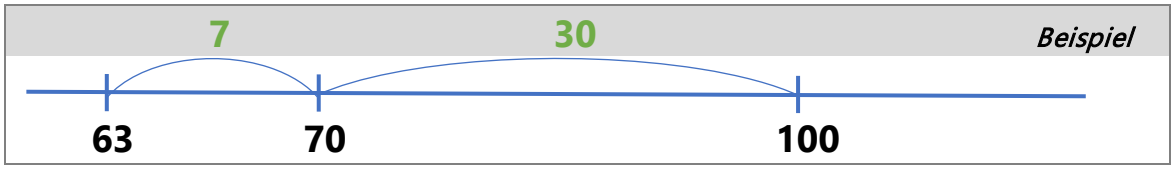

51 + _____ = 100

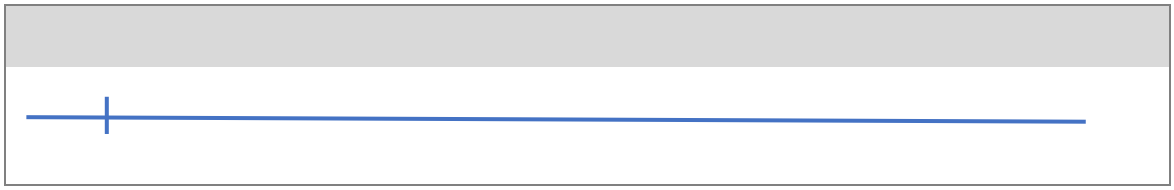

83 + _____ = 100

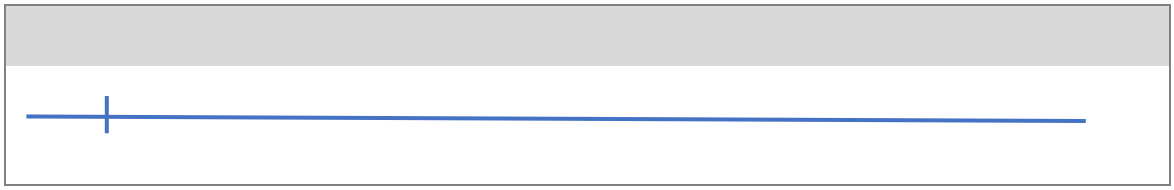

24 + _____ = 100

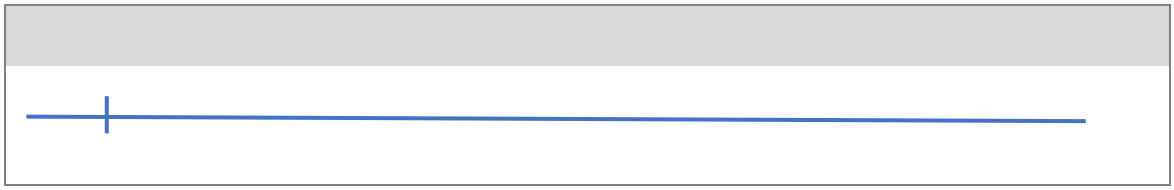

68 + _____ = 100

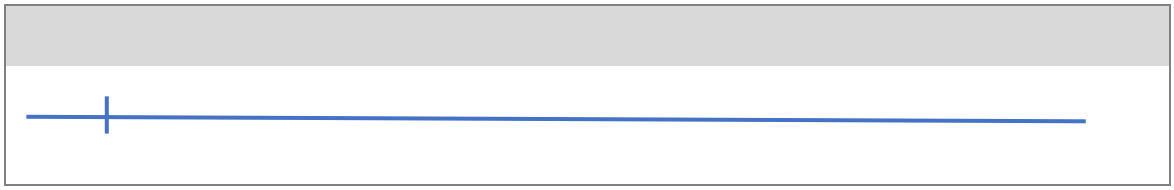

75 + _____ = 100

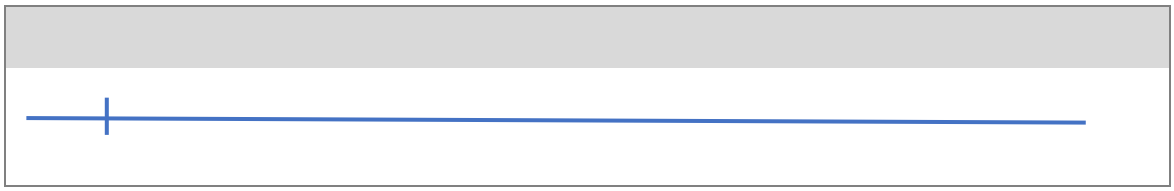

32 + _____ = 100

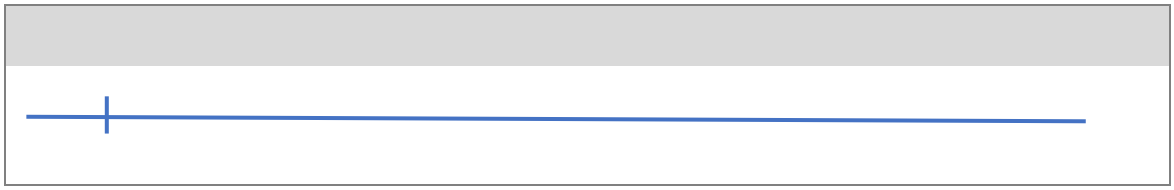

16 + _____ = 100

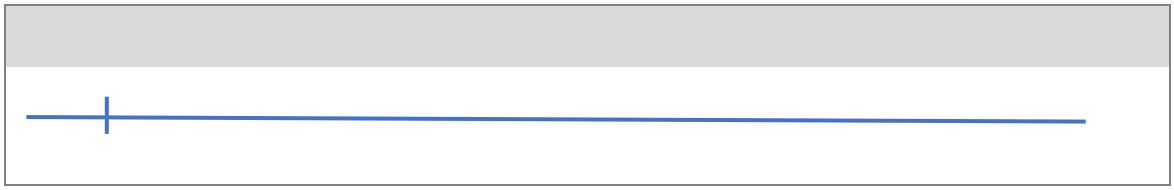

47 + _____ = 100

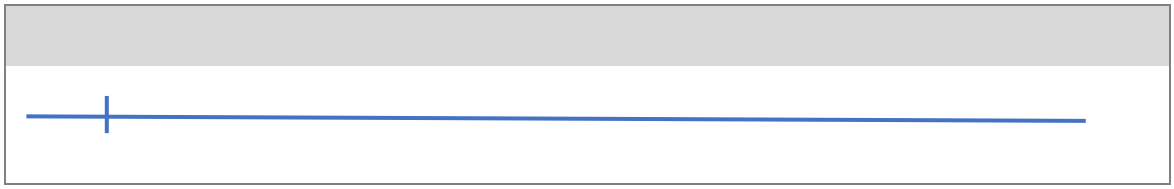

51 + _____ = 100

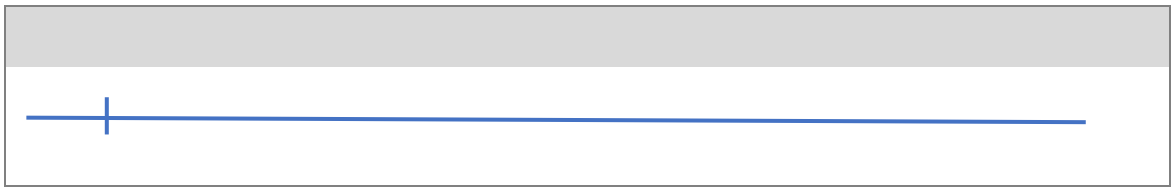

93 + _____ = 100

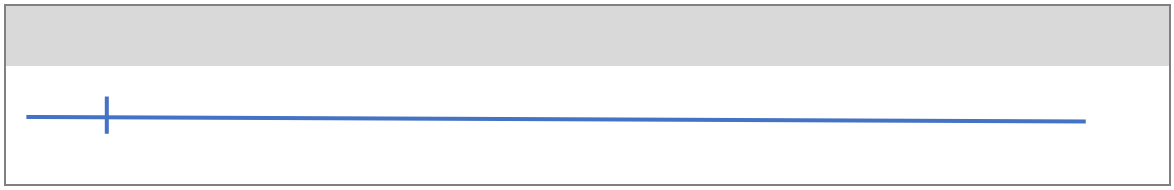

Welche Zahlen ergeben zusammen 100? Verbinde!

83	45	68	72
55	28	17	32